Prénom : .....

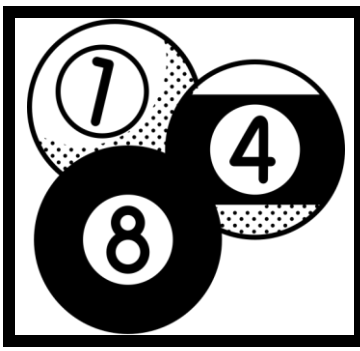

LE BILLARD

★★

1	2	3	4	5
6	7	8	9	10
11	12	13	14	15
	16	17	18	

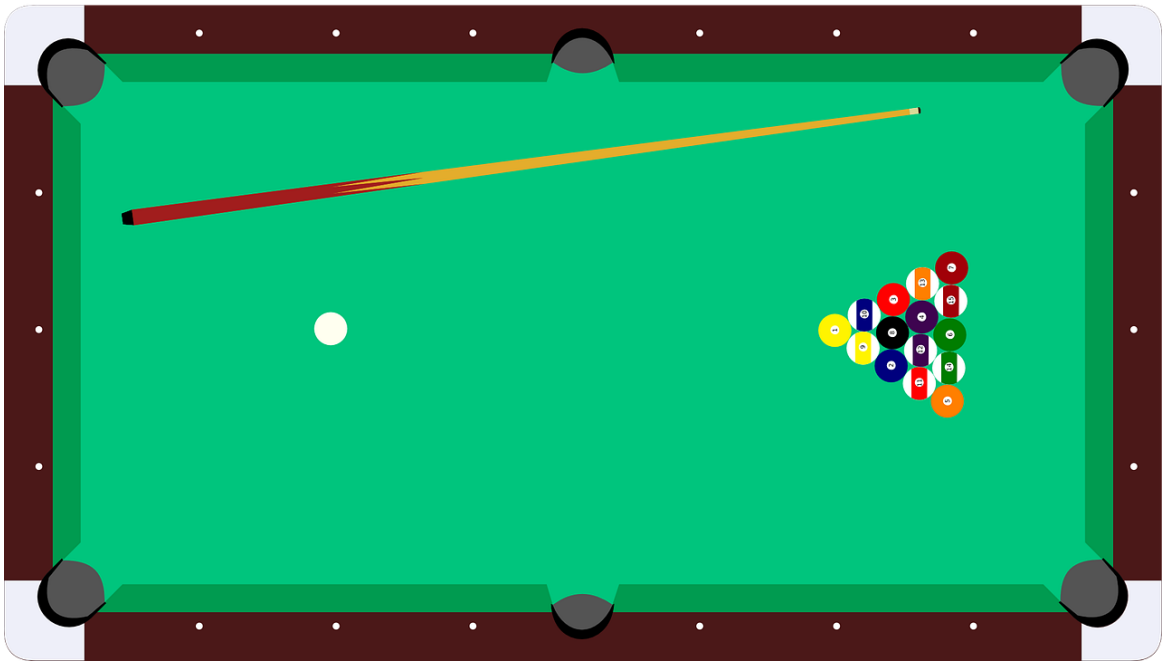

@quandjevoislavieenrep

COMMENT FAIRE ?

Différentes boules de billard sont présentées sur chaque fiche.

Chaque boule a une valeur.

Il faut que je relie ces boules pour faire un score, de plusieurs manières différentes.

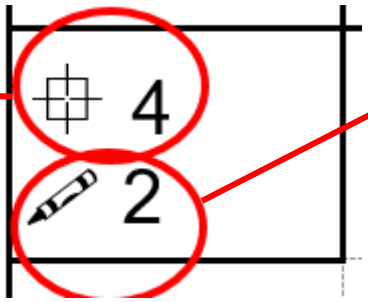

C'est écrit sur la fiche :

Score que je vise : il faut que je fasse « 4 » en reliant plusieurs boules.

Nombre de solutions différentes que je dois trouver.

EXEMPLE :

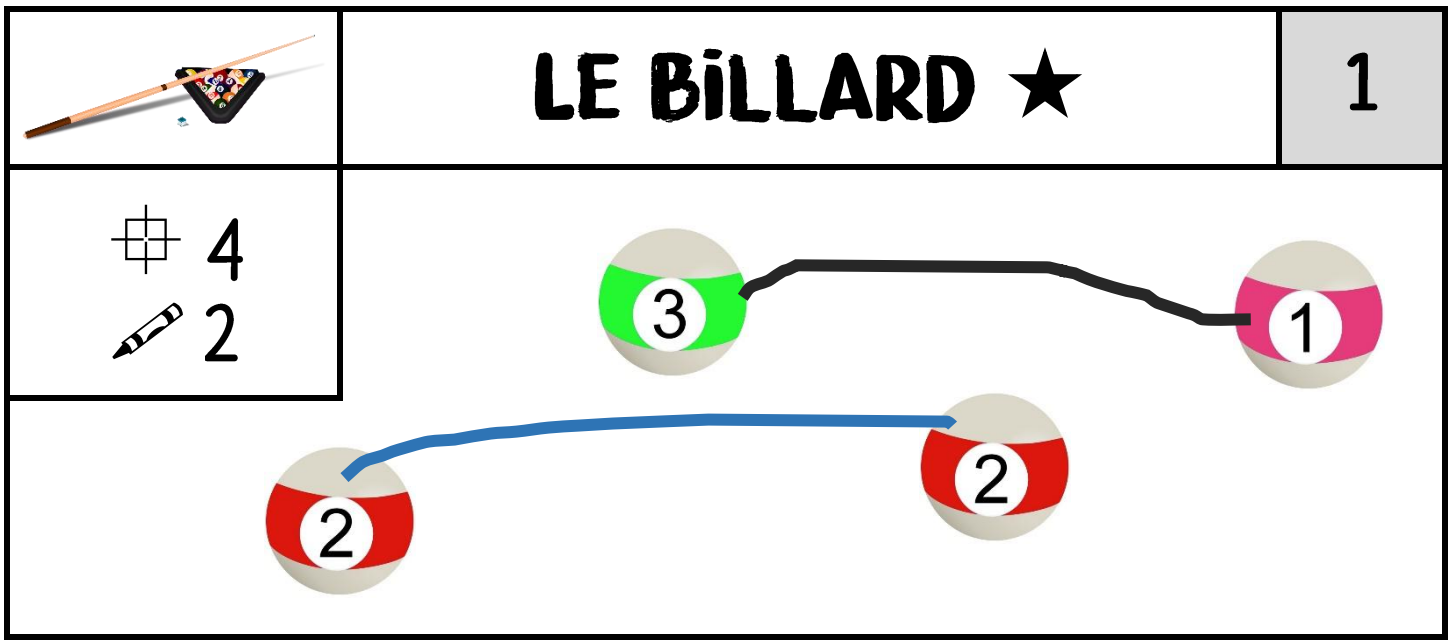

Pour faire 4, j'ai deux solutions 3 + 1 ou 2 + 2.

Je relie chaque solution d'une couleur différente.

ATTENTION

Une boule ne peut servir qu'une fois !

On peut utiliser plusieurs boules !

@quandjevoislavieenrep

LE BILLARD ★★ 1

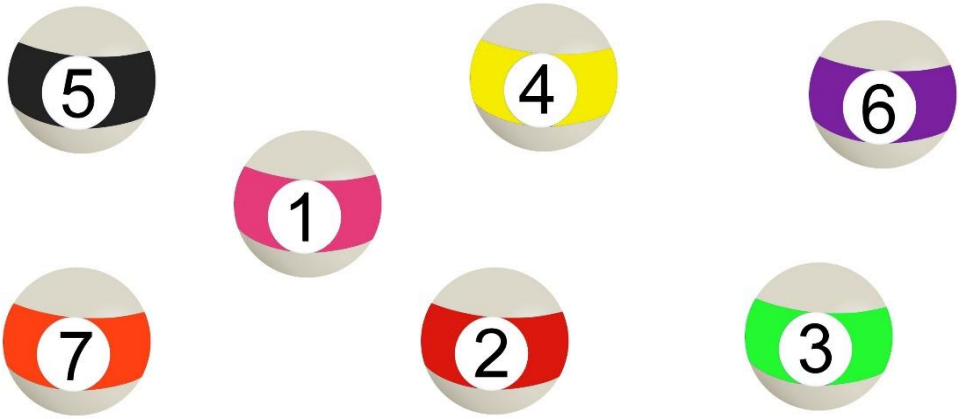

8
3

LE BILLARD ★★ 2

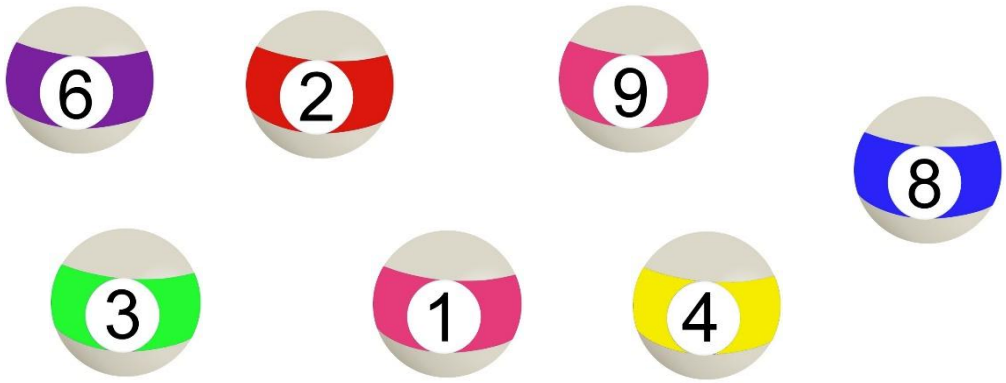

10
3

LE BILLARD ★★ 3

15
3

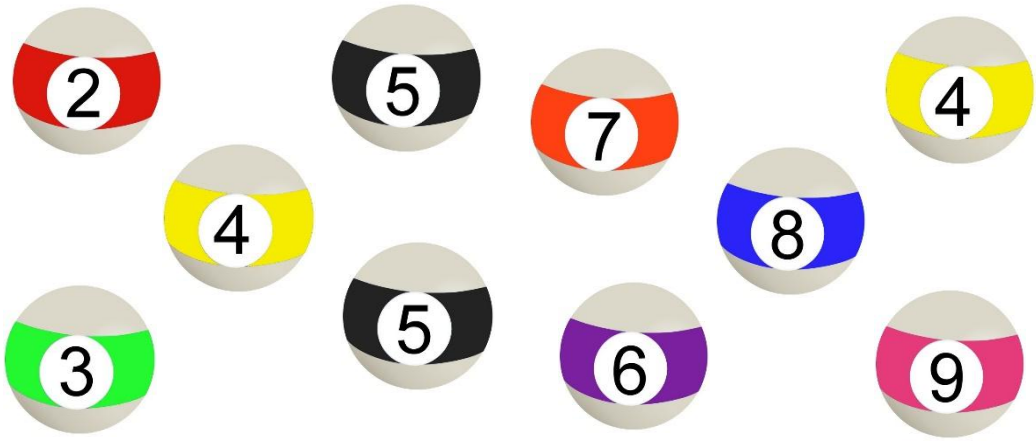

@quandjevoislavieenrep

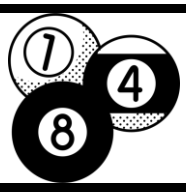

LE BILLARD ★★

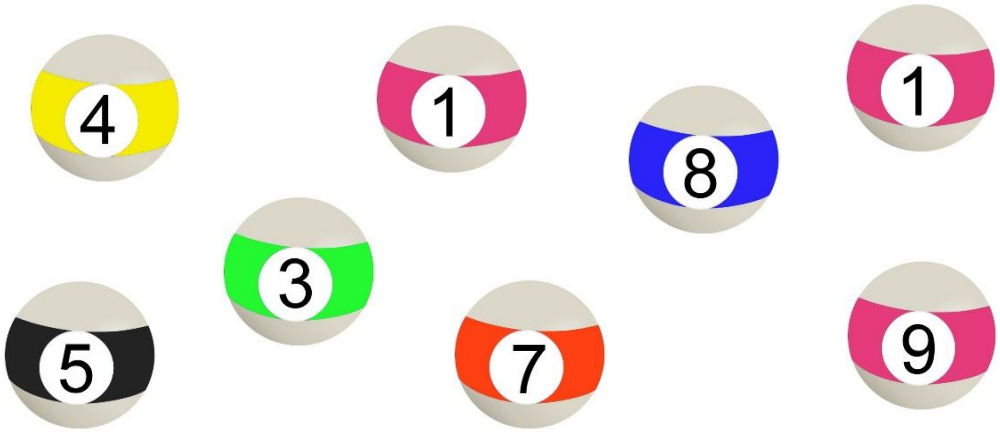

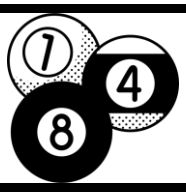

4

11

3

LE BILLARD ★★

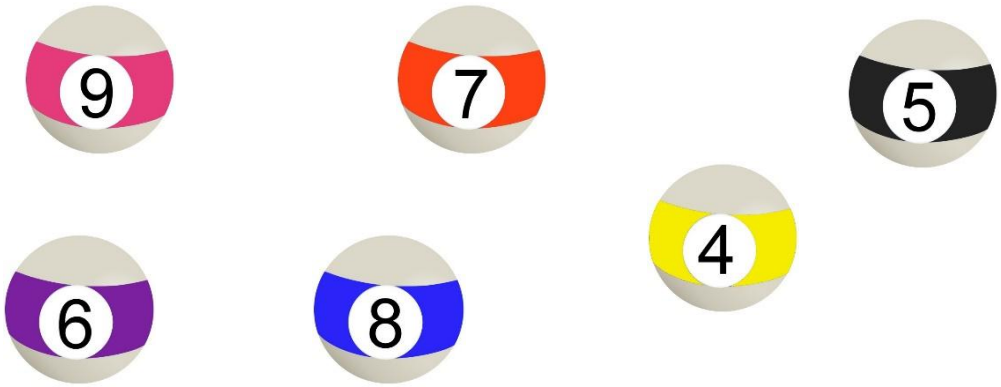

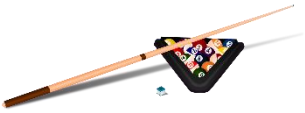

5

13

3

LE BILLARD ★★

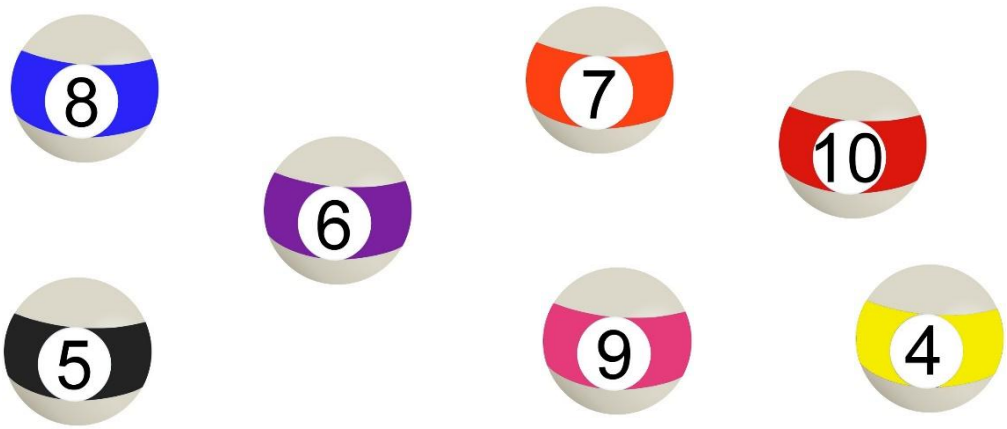

6

15

3

@quandjevoislavieenrep

LE BILLARD ★★ 7

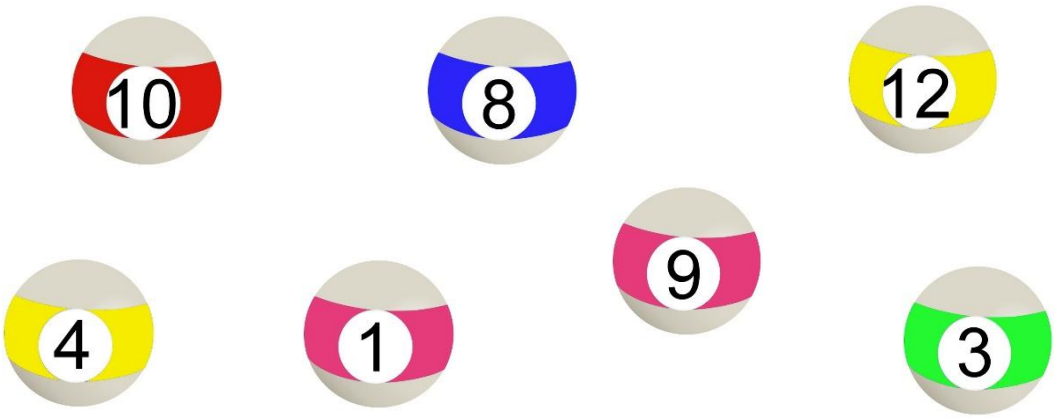

20
2

LE BILLARD ★★ 8

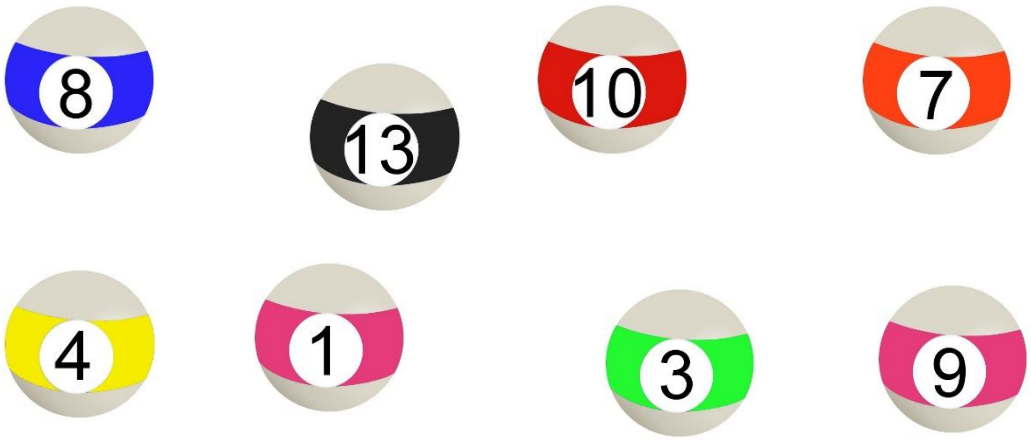

17
3

LE BILLARD ★★ 9

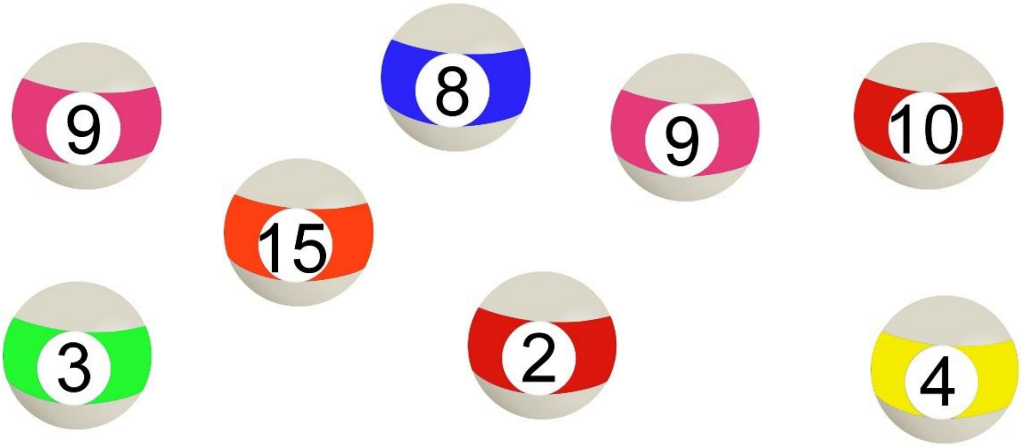

18
3

@quandjevoislavieenrep

LE BILLARD ★★ 10

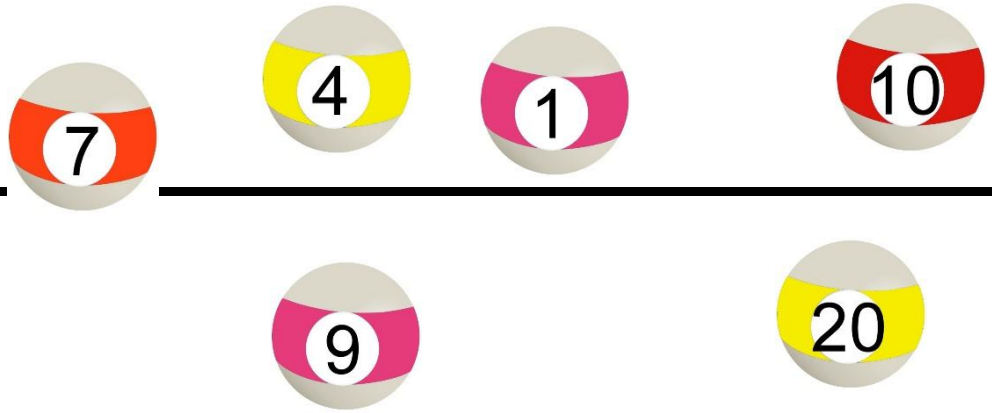

21
3

LE BILLARD ★★ 11

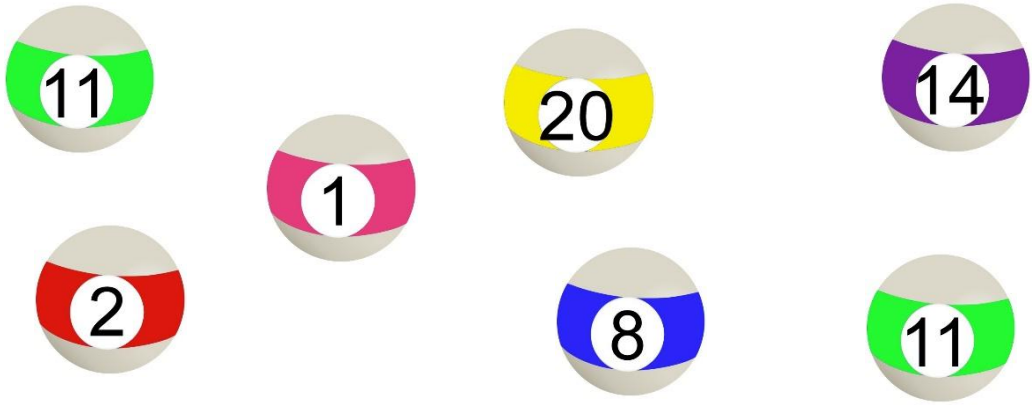

22
3

LE BILLARD ★★ 12

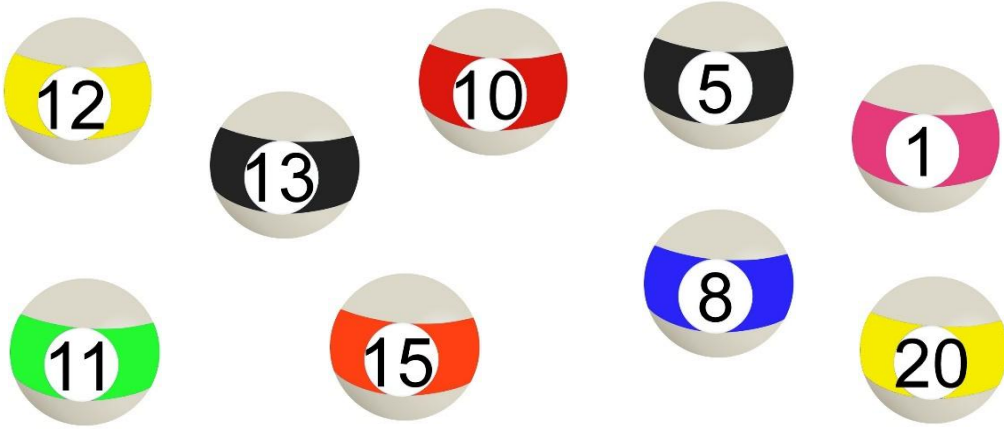

25
3

@quandjevoislavieenrep

LE BILLARD ★★ 13

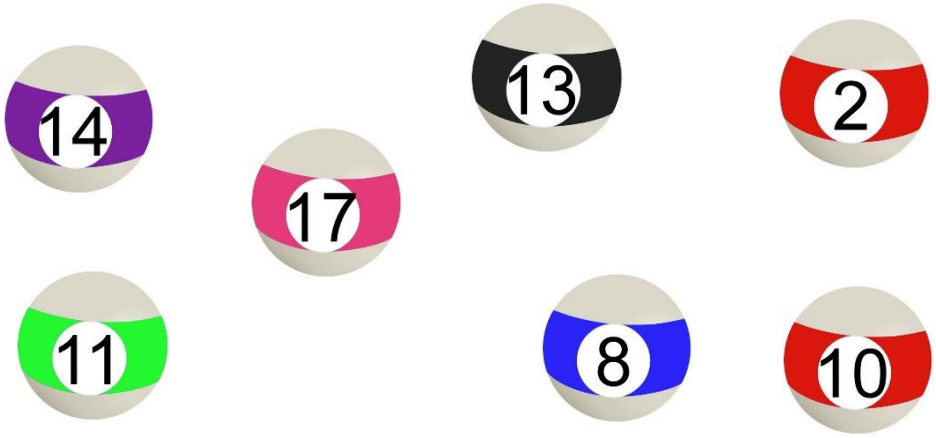

24
2

LE BILLARD ★★ 14

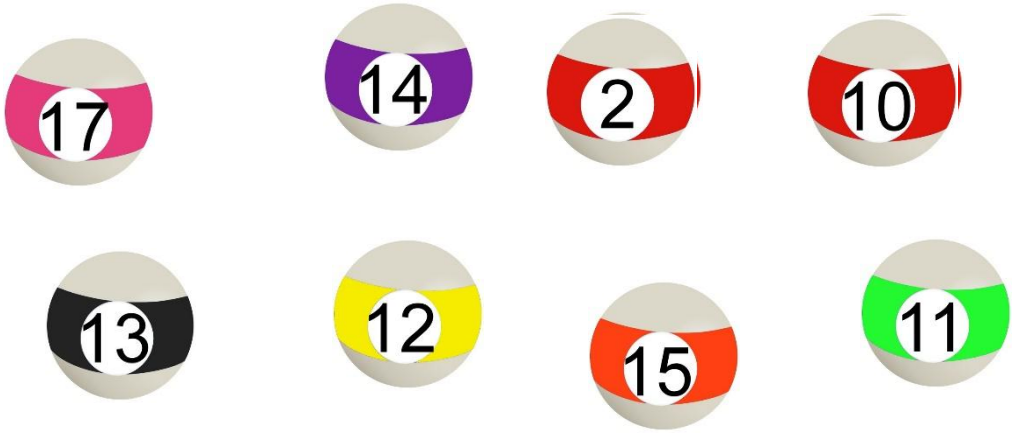

27
3

LE BILLARD ★★ 15

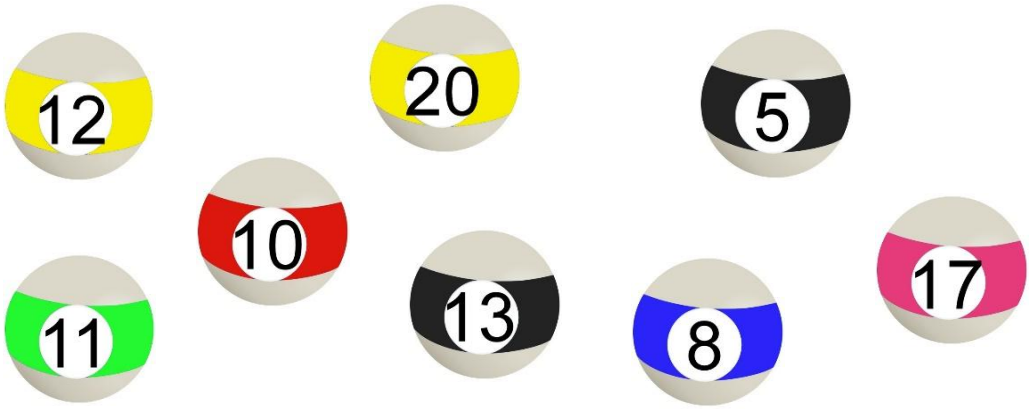

30
2

@quandjevoislavieenrep

LE BILLARD ★★ 16

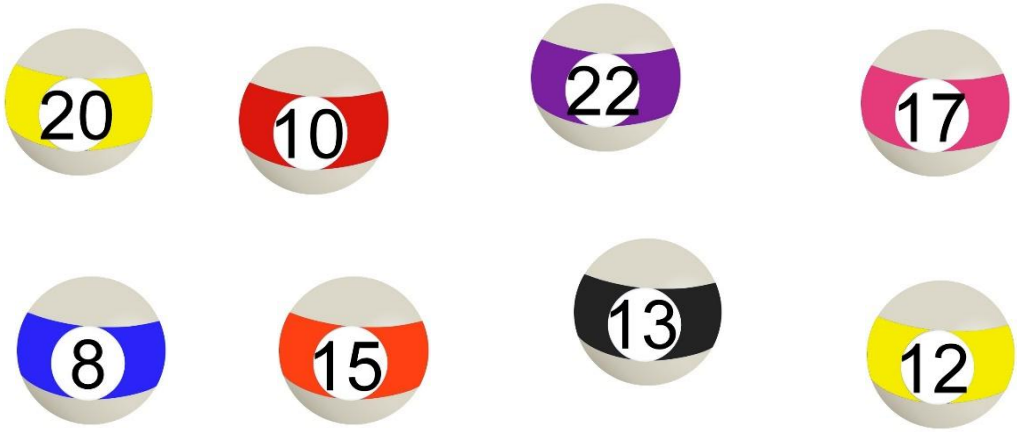

32
3

LE BILLARD ★★ 17

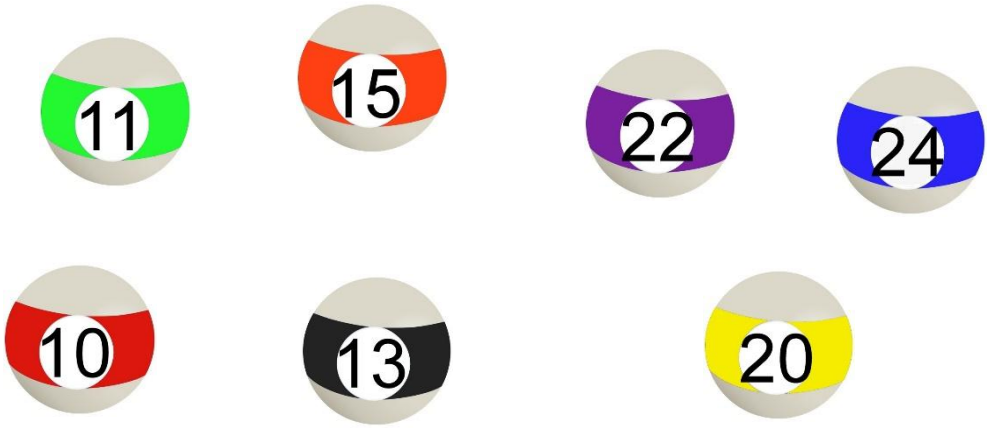

35
2

LE BILLARD ★★ 18

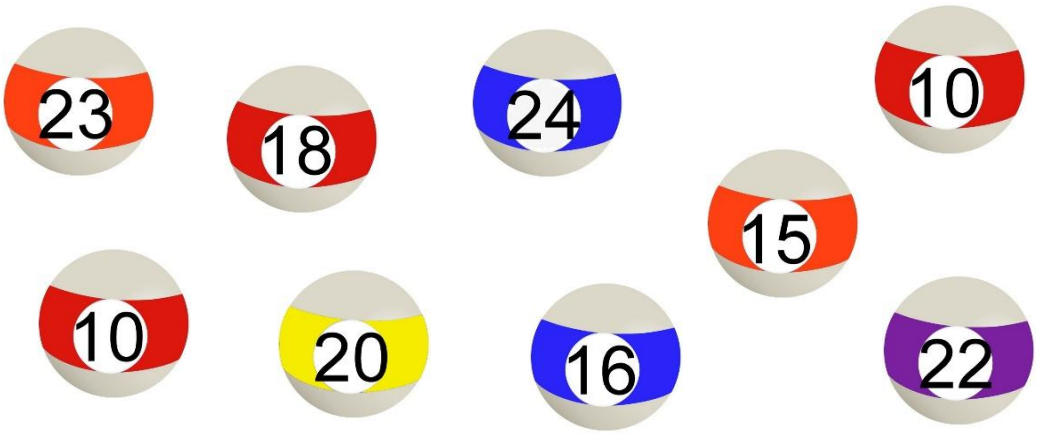

40
3

@quandjevoislavieenrep